# Rossmoyne Senior High School

**Semester Two Examination, 2017**

**Question/Answer booklet**

# MATHEMATICS SPECIALIST UNITS 3 AND 4

## Section One: Calculator-free

# SOLUTIONS

Student Number: In figures

| | | | | | | | |
|---|---|---|---|---|---|---|---|
| | | | | | | | |

In words _____

Your name _____

## Time allowed for this section

Reading time before commencing work: five minutes
Working time: fifty minutes

## Materials required/recommended for this section

***To be provided by the supervisor***
This Question/Answer booklet
Formula sheet

***To be provided by the candidate***
Standard items: pens (blue/black preferred), pencils (including coloured), sharpener, correction fluid/tape, eraser, ruler, highlighters

Special items: nil

## Important note to candidates

No other items may be taken into the examination room. It is **your** responsibility to ensure that you do not have any unauthorised material. If you have any unauthorised material with you, hand it to the supervisor **before** reading any further.

## Structure of this paper

| Section | Number of questions available | Number of questions to be answered | Working time (minutes) | Marks available | Percentage of examination |
|---|---|---|---|---|---|
| Section One: Calculator-free | 8 | 8 | 50 | 52 | 35 |
| Section Two: Calculator-assumed | 13 | 13 | 100 | 98 | 65 |
| | | | | **Total** | 100 |

## Instructions to candidates

1. The rules for the conduct of examinations are detailed in the school handbook. Sitting this examination implies that you agree to abide by these rules.

2. Write your answers in this Question/Answer booklet.

3. You must be careful to confine your response to the specific question asked and to follow any instructions that are specified to a particular question.

4. Additional working space pages at the end of this Question/Answer booklet are for planning or continuing an answer. If you use these pages, indicate at the original answer, the page number it is planned/continued on and write the question number being planned/continued on the additional working space page.

5. Show all your working clearly. Your working should be in sufficient detail to allow your answers to be checked readily and for marks to be awarded for reasoning. Incorrect answers given without supporting reasoning cannot be allocated any marks. For any question or part question worth more than two marks, valid working or justification is required to receive full marks. If you repeat any question, ensure that you cancel the answer you do not wish to have marked.

6. It is recommended that you do not use pencil, except in diagrams.

7. The Formula sheet is not to be handed in with your Question/Answer booklet.

**Section One: Calculator-free** **35% (52 Marks)**

This section has **eight (8)** questions. Answer **all** questions. Write your answers in the spaces provided.

Working time: 50 minutes.

---

**Question 1**

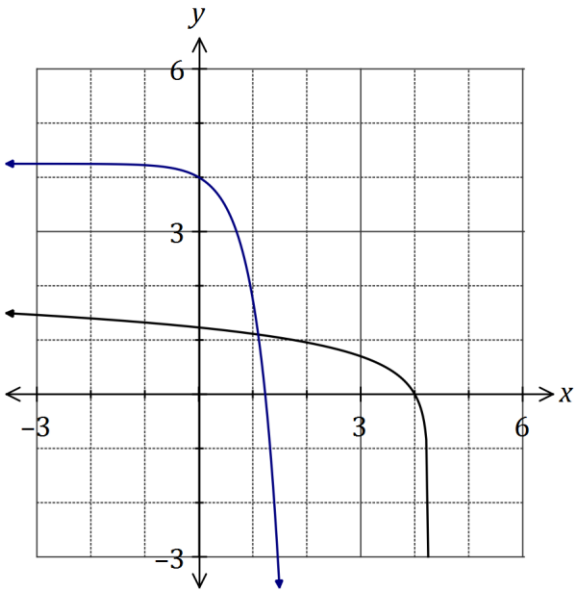

**(5 marks)**

The graph of $y = f(x)$ is shown below, where $f(x) = \log(17 - 4x)$.

(a) Explain why $y$ is a function of $x$ over the natural domain of $f$. (1 mark)

| Solution |
|---|
| A one-to-one relationship clearly exists. |
| **Specific behaviours** |
| ✓ reasonable explanation |

(b) Determine a function for the inverse of $f$. (2 marks)

| Solution |
|---|
| Let $x = \log(17 - 4y)$<br>$10^x = 17 - 4y$<br>$y = f^{-1}(x) = \dfrac{17 - 10^x}{4}$ |
| **Specific behaviours** |
| ✓ eliminates log<br>✓ expresses as function of $x$ |

(c) On the axes above, sketch the graph of the inverse of $f$. (2 marks)

| Solution |
|---|
| See graph |
| **Specific behaviours** |
| ✓ $x$ and $y$ intercepts<br>✓ clearly reflection of $f$ in line $y = x$ |

**Question 2** **(7 marks)**

(a) Given that $z - 2 - i$ is a factor of $z^4 + az^2 + b$, determine the values of the real constants $a$ and $b$. (4 marks)

| Solution |
|---|
| Let $z = 2 + i$<br>$z^2 = (2+i)(2+i) = 3 + 4i$<br>$z^4 = (3+4i)(3+4i) = -7 + 24i$<br><br>$-7 + 24i + 3a + 4ai + b = 0$<br>Im:$24 + 4a = 0 \Rightarrow a = -6$<br>Re: $-7 - 18 + b = 0 \Rightarrow b = 25$<br><br>$a = -6, \quad b = 25$ |
| **Specific behaviours** |
| ✓ identifies root and substitutes<br>✓ determines $z^4$ correctly<br>✓ equates Re and Im parts<br>✓ solves for constants |

(b) Solve the equation $z^4 + z^2 - 12 = 0$. (3 marks)

| Solution |
|---|
| $(z^2 + 4)(z^2 - 3) = 0$<br><br>$z = \pm 2i, \quad z = \pm\sqrt{3}$ |
| **Specific behaviours** |
| ✓ factorises<br>✓ Re solutions<br>✓ Im solutions |

**Question 3** **(7 marks)**

Let $u = 1 + \sqrt{3}i$ and $z = -1 - i$.

(a) Determine the argument of $u^4 z$. (3 marks)

| Solution |
|---|
| $\arg u^4 = 4 \times \frac{\pi}{3} = \frac{4\pi}{3}$<br>$\arg z = -\frac{3\pi}{4}$<br>$\arg(u^4 z) = \frac{4\pi}{3} + \left(-\frac{3\pi}{4}\right) = \frac{7\pi}{12}$ |
| **Specific behaviours** |
| ✓ indicates $\arg u^4$ and $\arg z$<br>✓ indicates addition of arguments<br>✓ states required argument |

(b) Determine the real part of $(iu)^6$. (4 marks)

| Solution |
|---|
| $iu = -\sqrt{3} + i$<br>$= 2 \operatorname{cis} \frac{5\pi}{6}$<br>$(iu)^6 = 2^6 \operatorname{cis} \pi$<br>$\text{Re part} = -2^6 = -64$ |
| **Specific behaviours** |
| ✓ indicates $iu$<br>✓ expresses $iu$ in polar form<br>✓ determines $(iu)^6$<br>✓ states real part |

**Question 4** **(7 marks)**

(a) Determine the slope of the graph of $2x^2 + y^2 = 3xy$ at the point $(1, 2)$. (3 marks)

| Solution |
|---|
| $4x + 2yy' = 3y + 3xy'$<br><br>$4 + 4y' = 6 + 3y'$<br><br>$y' = 2$ |
| **Specific behaviours** |
| ✓ differentiates LHS<br>✓ differentiates RHS<br>✓ substitutes and simplifies |

(b) Use the substitution $u = 5x^2 - 4$ to express $\int_1^2 \frac{10x}{\sqrt{5x^2 - 4}}\, dx$ in terms of $u$ and hence evaluate the integral. (4 marks)

| Solution |
|---|
| $u = 5x^2 - 4 \;\Rightarrow du = 10x\, dx$<br><br>$x = 1, u = 1;\;\; x = 2, u = 16$<br><br>$\int_1^2 \frac{10x}{\sqrt{5x^2 - 4}}\, dx = \int_1^{16} \frac{1}{\sqrt{u}}\, du$<br><br>$= \left[2\sqrt{u}\right]_1^{16} = 8 - 2 = 6$ |
| **Specific behaviours** |
| ✓ expresses integrand in terms of $u$<br>✓ changes limits<br>✓ antidifferentiates<br>✓ evaluates |

**Question 5** **(6 marks)**

Two functions are defined by

$$f(x) = \frac{x+1}{1-x^2} \quad \text{and} \quad g(x) = x - 3.$$

(a) Determine $g \circ f(-2)$. (1 mark)

| Solution |
|---|
| $f(-2) = \frac{1}{3}, \quad g\left(\frac{1}{3}\right) = -\frac{8}{3}, \quad g \circ f(-2) = -\frac{8}{3}$ |
| **Specific behaviours** |
| ✓ evaluates |

(b) Determine a simplified expression for $f \circ g(x)$ and state the domain and range for this composite function. (5 marks)

| Solution |
|---|
| $f(x) = \frac{1+x}{(1-x)(1+x)}$ <br> $f \circ g(x) = \frac{1+x-3}{(1-x+3)(1+x-3)}$ <br> $= \frac{1}{4-x}, x \neq 2$ <br> $D_{fog} = \{x: x \neq 4, x \neq 2\}$ <br> $R_{fog} = \left\{y: y \neq 0, y \neq \frac{1}{2}\right\}$ |
| **Specific behaviours** |
| ✓ correct expression for composite <br> ✓ simplifies composite <br> ✓ correct domain <br> ✓ range: includes $y \neq 0$ <br> ✓ correct range |

**Question 6** **(5 marks)**

A plane passes through the points $A(0,1,0)$, $B(1,3,-2)$ and $C(-2,-1,1)$. Determine the Cartesian equation of the plane.

| Solution |
|---|
| $\overrightarrow{AB} = \begin{pmatrix} 1 \\ 2 \\ -2 \end{pmatrix}, \overrightarrow{AC} = \begin{pmatrix} -2 \\ -2 \\ 1 \end{pmatrix}$ <br> $\begin{pmatrix} -2 \\ -2 \\ 1 \end{pmatrix} \times \begin{pmatrix} 1 \\ 2 \\ -2 \end{pmatrix} = \begin{pmatrix} -2 \\ 3 \\ 2 \end{pmatrix}$ <br> $\begin{pmatrix} 0 \\ 1 \\ 0 \end{pmatrix} \cdot \begin{pmatrix} -2 \\ 3 \\ 2 \end{pmatrix} = 3$ <br> $-2x + 3y + 2z = 3$ |
| **Specific behaviours** |
| ✓ determines two vectors in plane <br> ✓ indicates use of cross product to find normal <br> ✓ correct normal <br> ✓ determines constant $d$ <br> ✓ states equation in Cartesian form |

**Question 7** **(7 marks)**

(a)

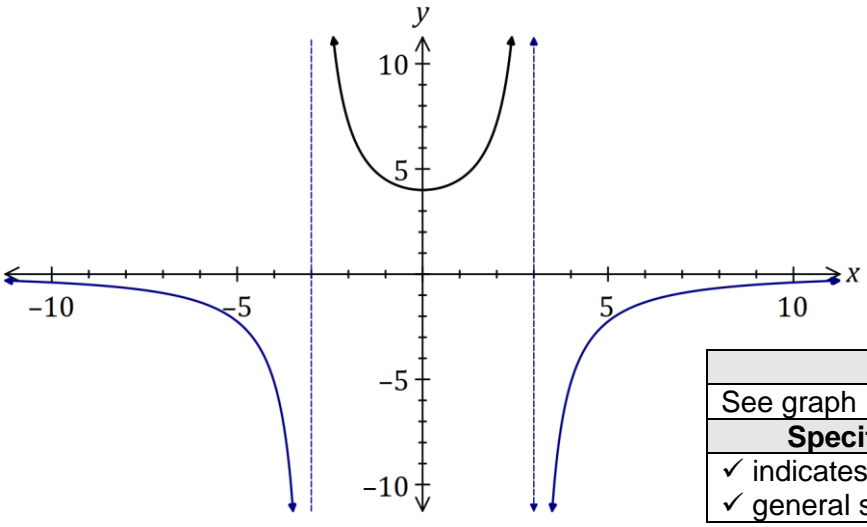

Part of the graph with equation $y = \dfrac{-36}{x^2 - 9}$ is shown below.

Complete the sketch, clearly indicating the location of any asymptotes. (2 marks)

| Solution |
|---|
| See graph |
| **Specific behaviours** |
| ✓ indicates vertical asymptotes<br>✓ general shape |

(b) Determine the area bounded by $y = \dfrac{-36}{x^2 - 9}$, the $x$-axis, the $y$-axis and the line $x = -2$.

(5 marks)

**Solution**

$$\frac{-36}{x^2 - 9} = \frac{-36}{(x-3)(x+3)} = \frac{A}{x-3} + \frac{B}{x+3}$$

$$A(x+3) + B(x-3) = -36 \Rightarrow A = -6, B = 6$$

$$\int_{-2}^{0} \frac{-6}{x-3} + \frac{6}{x+3}\,dx = [-6\ln|x-3| + 6\ln|x+3|]_{-2}^{0}$$

$$= [-6\ln 3 + 6\ln 3] - [-6\ln 5 - 0]$$

$$A = 6\ln 5$$

**Specific behaviours**

✓ indicates use of partial fractions
✓ correct partial fractions
✓ indicates definite integral
✓ integrates correctly, using absolute values
✓ correct area

**Question 8** **(8 marks)**

(a) Determine all solutions to the complex equation $3^3z^6 = \frac{1}{2}(-\sqrt{3}+i)$ in the form $r\operatorname{cis}\theta$ where $r > 0$ and $-\pi < \theta \leq \pi$. (5 marks)

**Solution**

$$3^3z^6 = \operatorname{cis}\frac{5\pi}{6}$$
$$z^6 = \frac{1}{3^3}\operatorname{cis}\frac{5\pi}{6}$$
$$z = \frac{1}{\sqrt{3}}\operatorname{cis}\left(\frac{5\pi}{36}+\frac{k\pi}{3}\right), k = -3,-2,-1,0,1,2$$
$$z_1 = \frac{1}{\sqrt{3}}\operatorname{cis}\frac{-31\pi}{36}$$
$$z_2 = \frac{1}{\sqrt{3}}\operatorname{cis}\frac{-19\pi}{36}$$
$$z_3 = \frac{1}{\sqrt{3}}\operatorname{cis}\frac{-7\pi}{36}$$
$$z_4 = \frac{1}{\sqrt{3}}\operatorname{cis}\frac{5\pi}{36}$$
$$z_5 = \frac{1}{\sqrt{3}}\operatorname{cis}\frac{17\pi}{36}$$
$$z_5 = \frac{1}{\sqrt{3}}\operatorname{cis}\frac{29\pi}{36}$$

**Specific behaviours**

✓ expresses $z^6$ in polar form
✓ uses De Moivre's theorem
✓ expresses general solution in terms of $k$
✓ states one correct root
✓ states all six roots correctly

(b) If $w$ is any complex fifth root of unity, simplify $(1+w)(1+w^2)(1+w^3)$. (3 marks)

**Solution**

$w^5 = 1$ and $1 + w + w^2 + w^3 + w^4 = 0$ hence

$$\begin{aligned}(1+w)(1+w^2)(1+w^3) &= (1+w+w^2+w^3)(1+w^3)\\ &= 1+w+w^2+w^3+w^3+w^4+w^5+w^6\\ &= w^3+1+w^6\\ &= w^3+w+1\end{aligned}$$

**Specific behaviours**

✓ uses fifth power of root
✓ uses sum of roots
✓ simplifies

**End of questions**

Additional working space

Question number: _____

© 2017 WA Exam Papers. Rossmoyne Senior High School has a non-exclusive licence to copy and communicate this document for non-commercial, educational use within the school. No other copying, communication or use is permitted without the express written permission of WA Exam Papers. SN085-104-2.